1

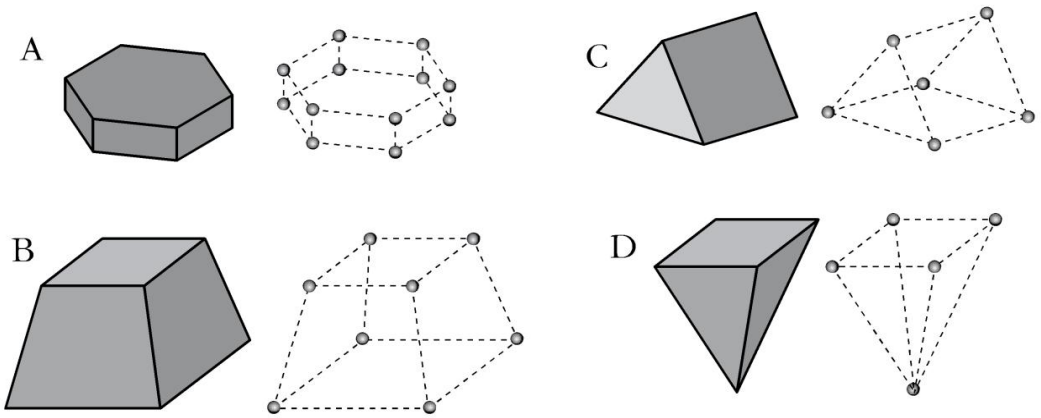

Observa y completa la tabla.

	N.º DE CARAS	N.º DE VÉRTICES	N.º DE ARISTAS
A			
B			
C			
D			

2

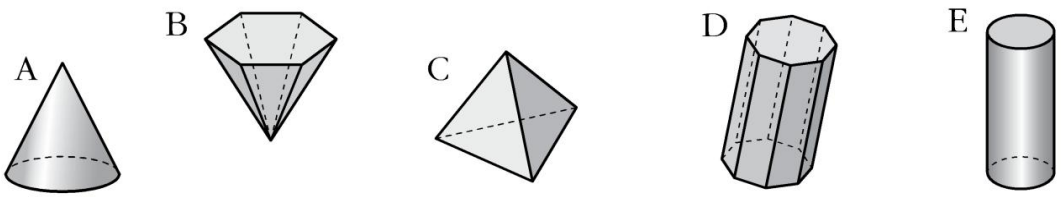

Observa los siguientes cuerpos geométricos y contesta.

¿Cuáles son cuerpos redondos? .....

6 Observa los cuerpos geométricos y completa la tabla:

	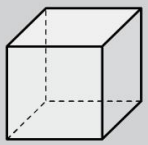	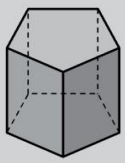	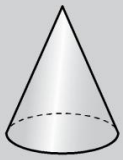	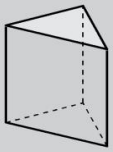	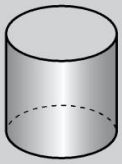	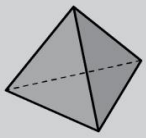
Vista de frente						
Vista desde arriba						