Nombre: _____ Fecha: _____

Observa las balanzas y relaciona.

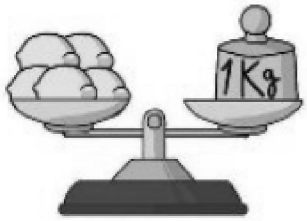

Pesa 1 kg.

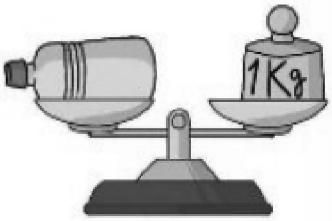

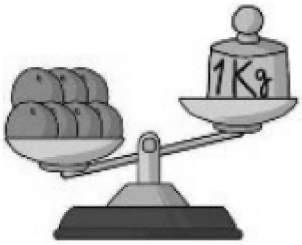

Pesa más de 1 kg.

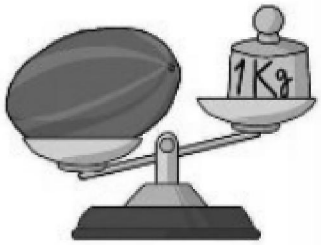

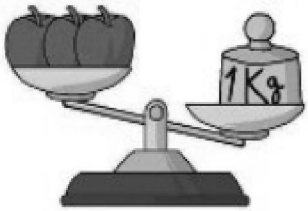

Pesa menos de 1 kg.

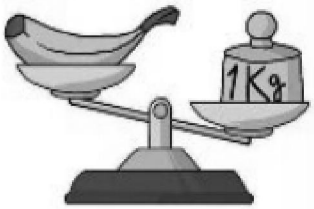

Escribe el peso.

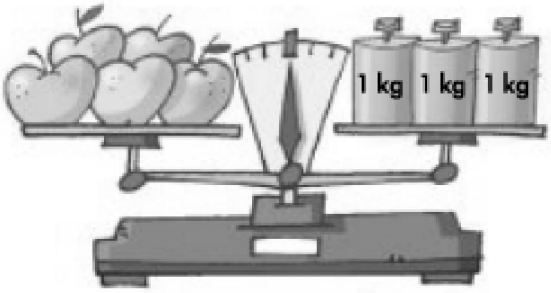

Las manzanas pesan ☐ kilos.

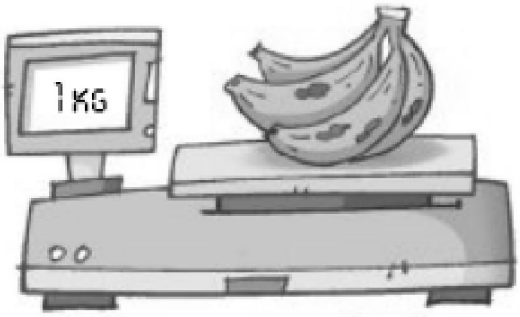

Los plátanos pesan ☐ kilo.

Dibuja lo que falta.

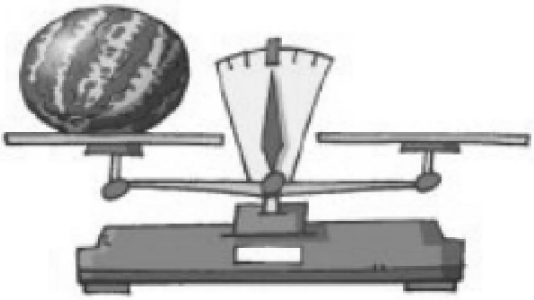

La sandía pesa 2 kilos.

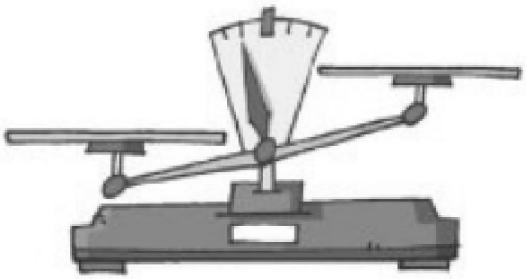

Las cerezas pesan más de 1 kilo.